Escola: _____

Nome: _____ **N.º:** ___ **Ano:** ___ **Turma:** __

1. A **Hypatia** e o **Tobias** fizeram, cada um, uma figura no ***geoplano***.

Qual deles tem a figura com mais ângulos retos?

Assinala a opção correta e confirma a tua resposta, **usando o esquadro**.

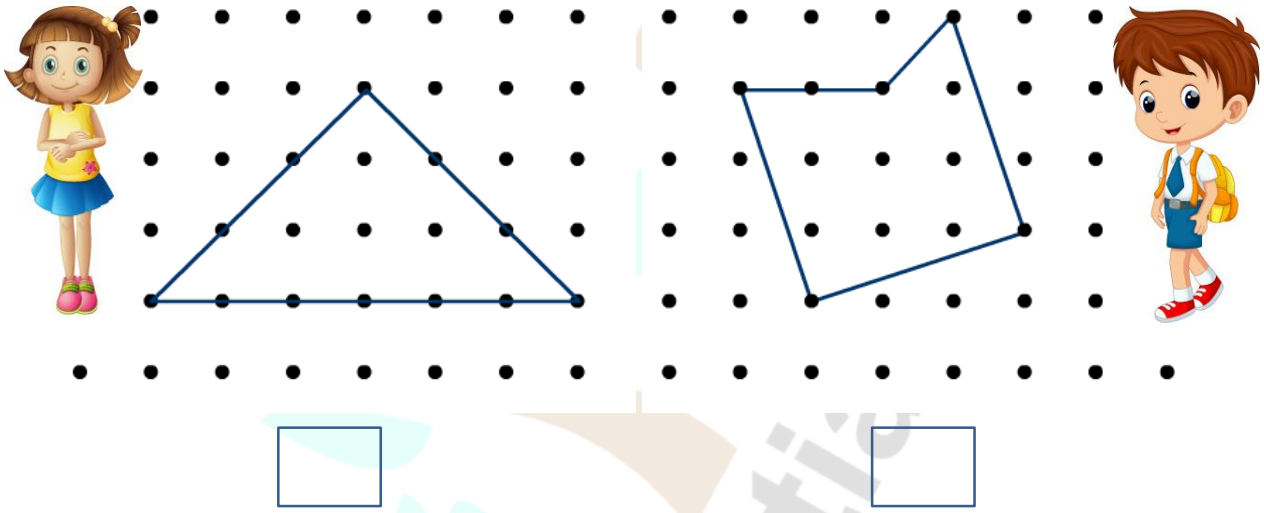

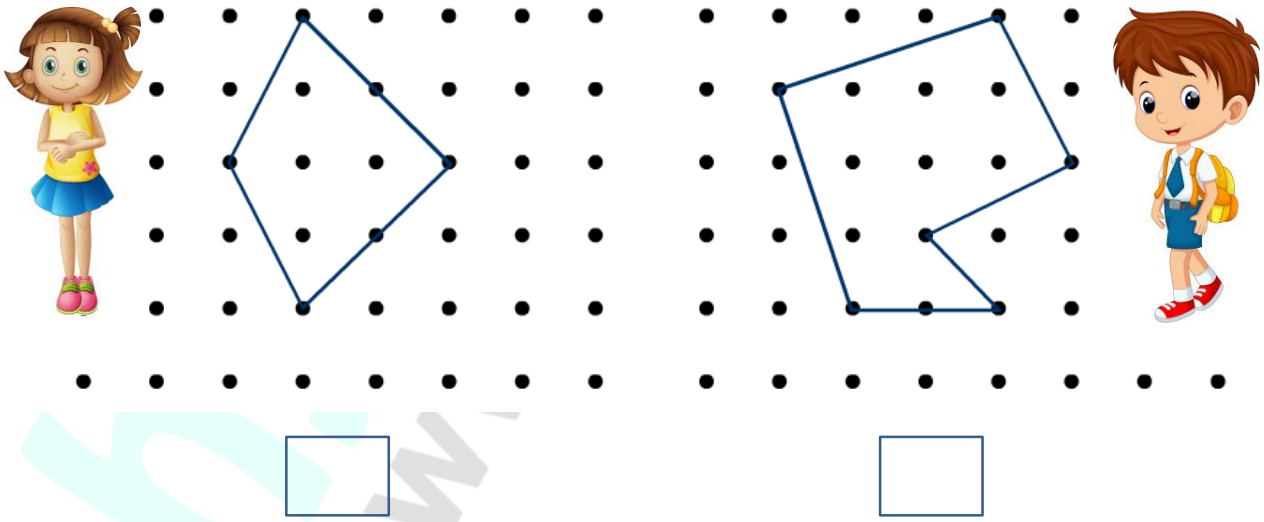

© HYPATIAMAT 2020

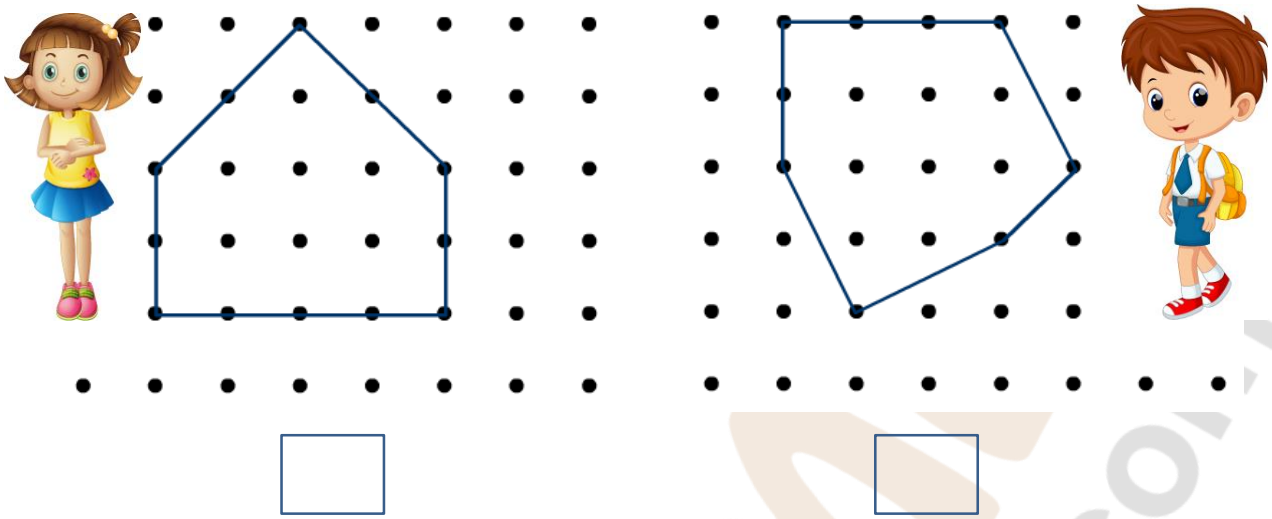

2. Classifica o ângulo representado na figura 1.

Desenha na figura 2 um ângulo reto, na figura 3 um ângulo obtuso e na figura 4 um ângulo raso.

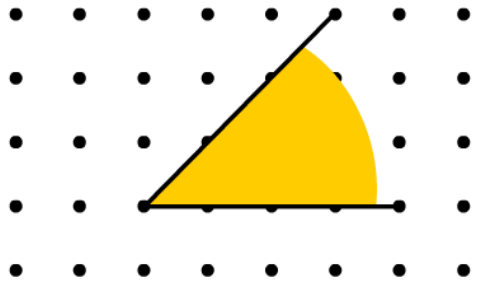

Figura 1

Ângulo _____

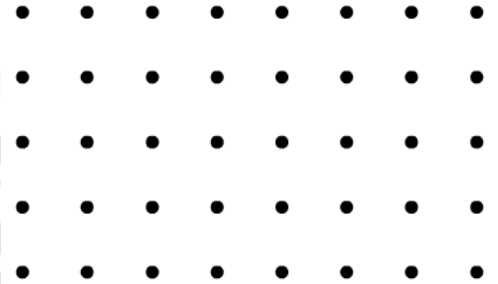

Figura 2

Ângulo reto

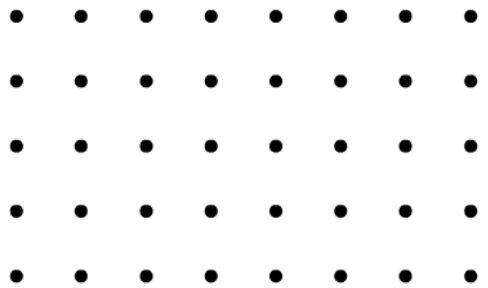

Figura 3

Ângulo obtuso

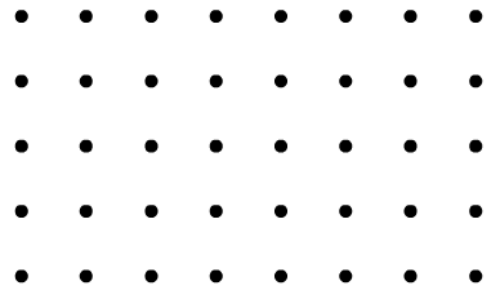

Figura 4

Ângulo raso

© HYPATIAMAT 2020

3. O Pedro quer desenhar um pentágono, usando os vértices da quadrícula.

Já desenhou 3 lados (estão a vermelho).

Desenha os lados restantes, **utilizando um esquadro**, sabendo que terá 3 ângulos retos. Encontra duas maneiras diferentes de o fazeres.

Desenho 1

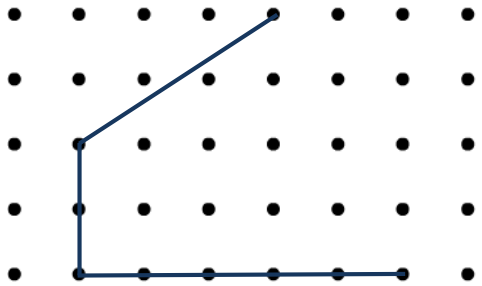

Desenho 2

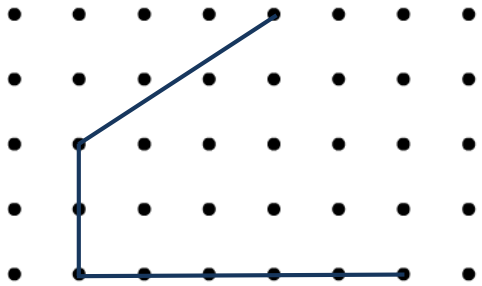

© HYPATIAMAT 2020